A rhombus is:_____

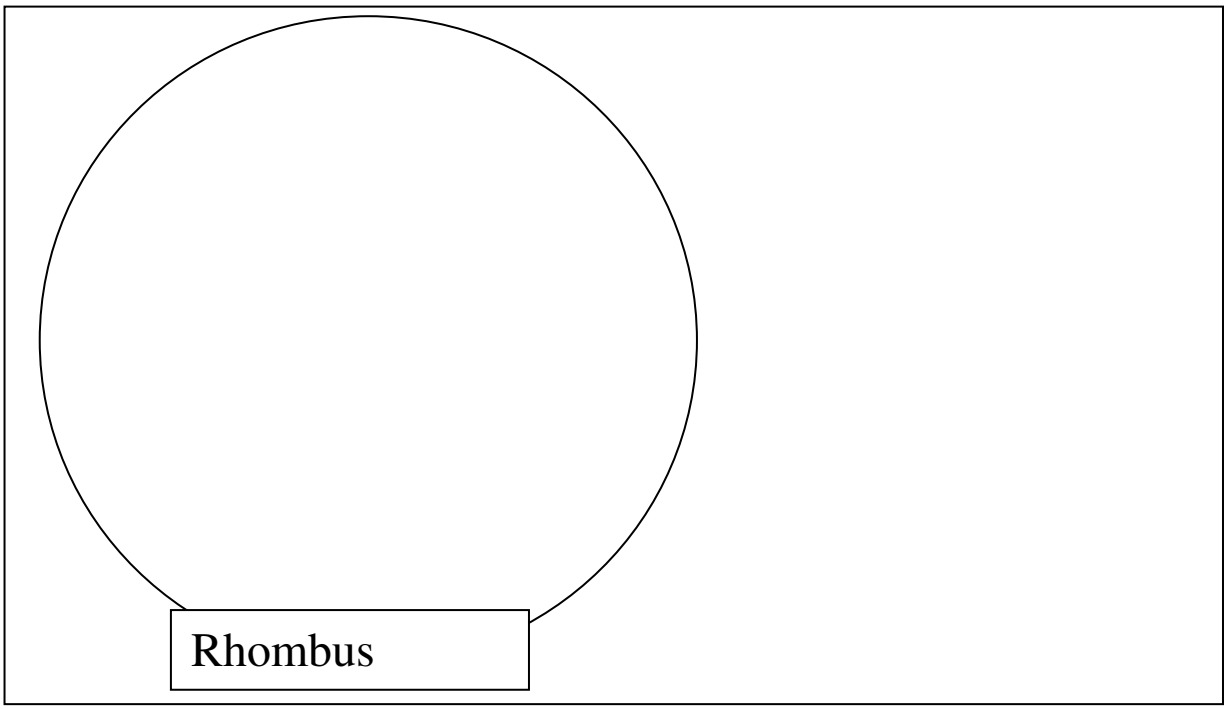

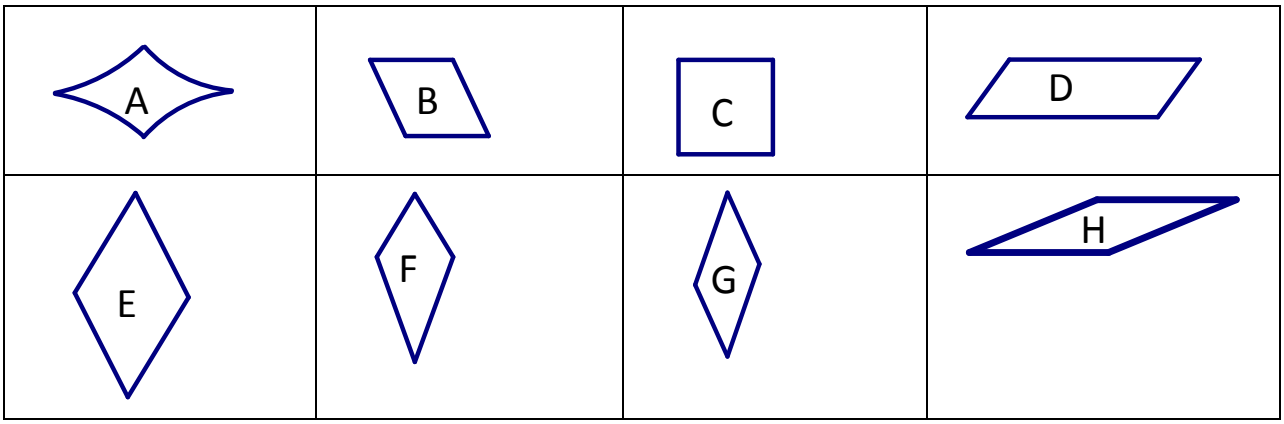

Is it a rhombus or not? Cut out the shapes at the bottom of the page. Decide if each shape is a rhombus or not. If it is a rhombus, tape it inside the circle. If it is not a rhombus tape it outside the circle.