(in class: mark all reflection lines and find the angles of rotational symmetry for each)

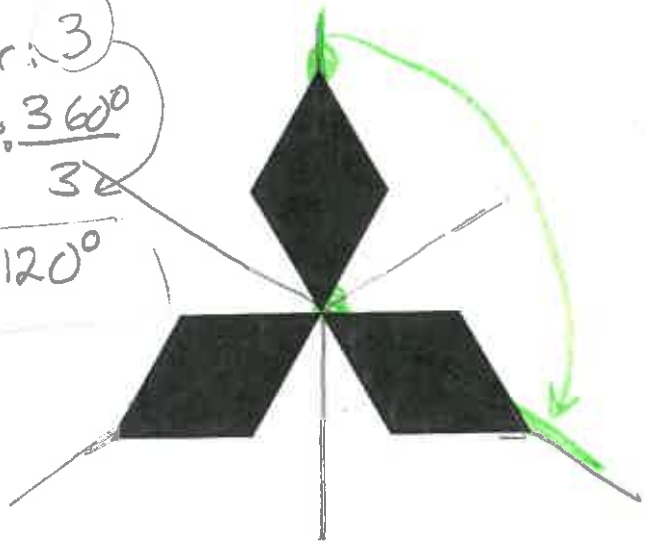

Order: 3

angle: $\frac{360^\circ}{3}$

$= 120^\circ$

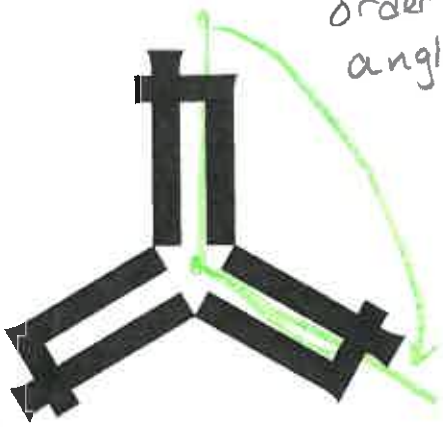

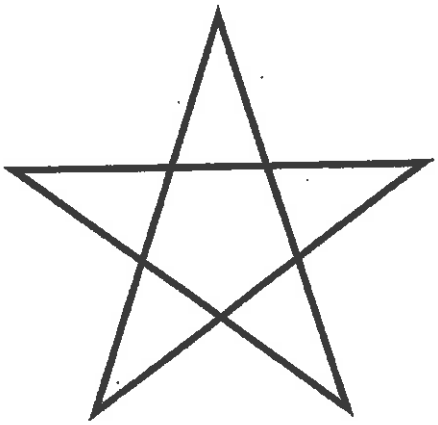

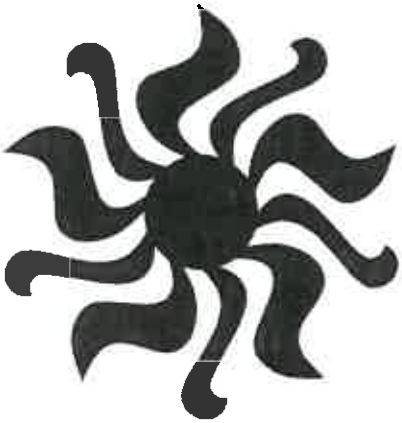

order 3
angle 120°

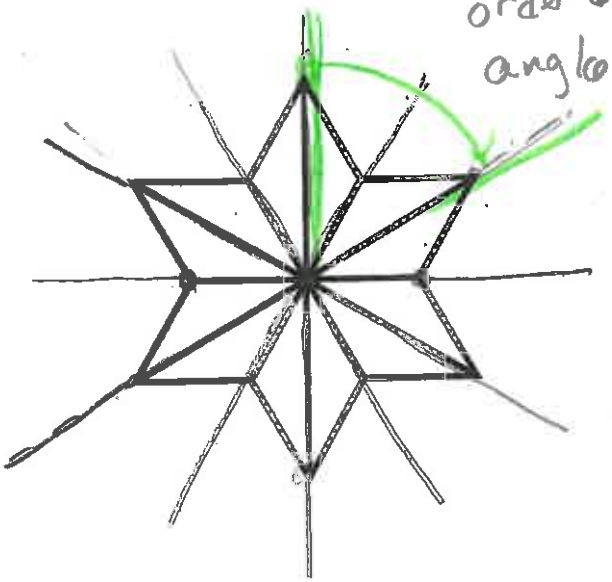

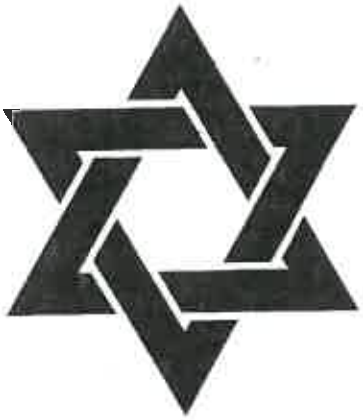

order 6
angle 60°

© Dale Seymour Publications®