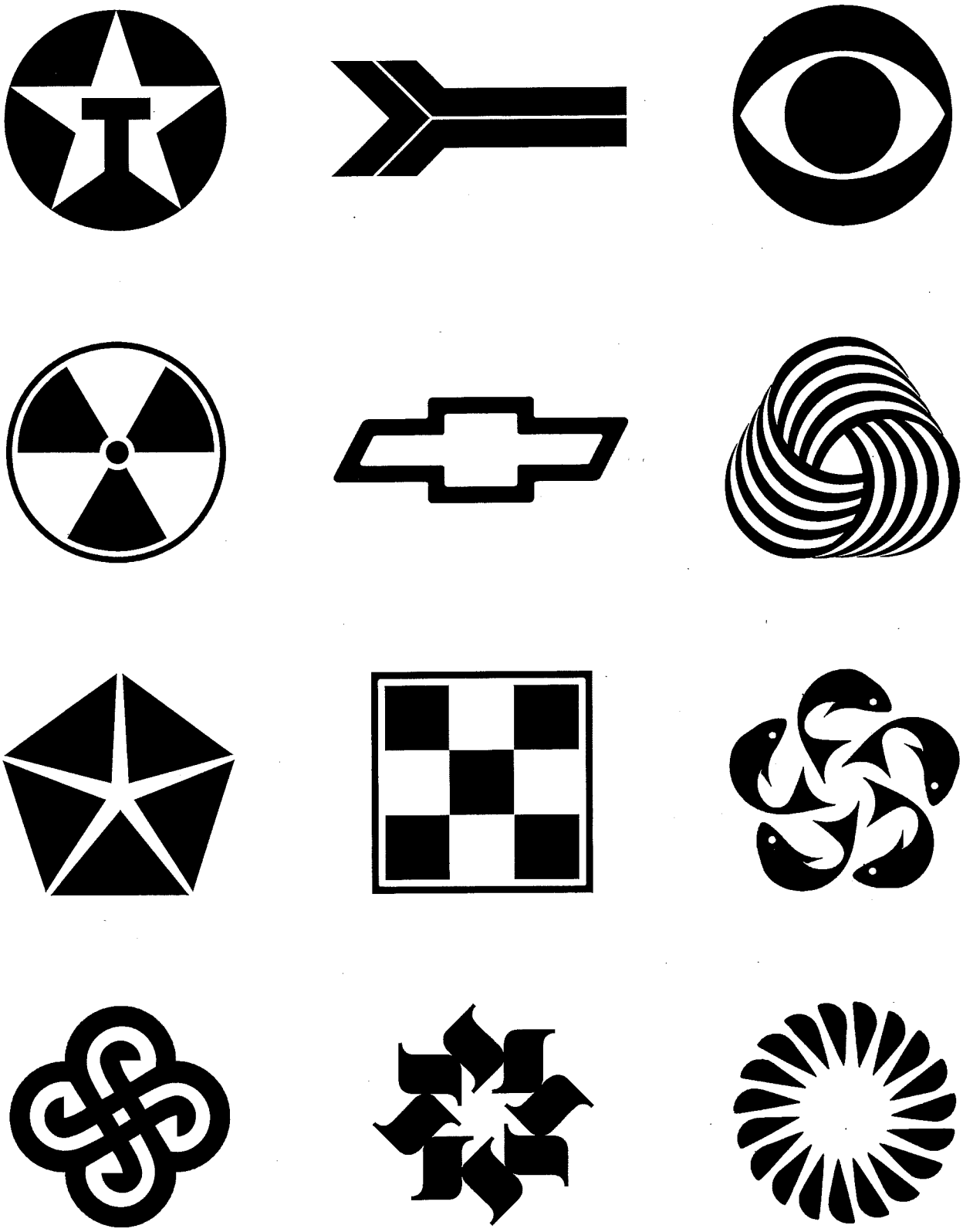

Mark (with a line) all of the lines of reflection symmetry.
Tell the angle (smallest) for all of the shapes with rotational symmetry
Draw the rotation angle (if any)

© Dale Seymour Publications®