2-step transformations:

1.

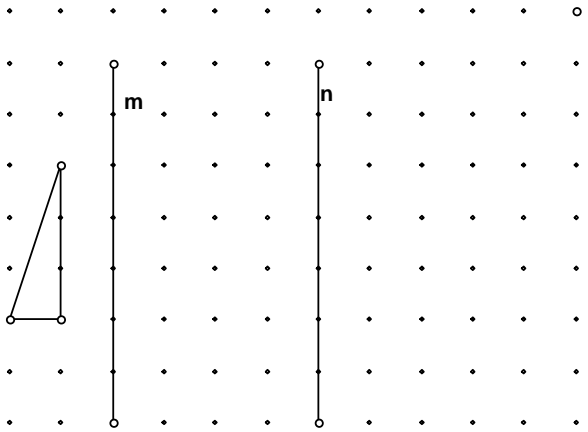

Show the position of the triangle if you reflect first in m and then in n.

This same thing can be done in one step by a translation. Describe that translation:

2.

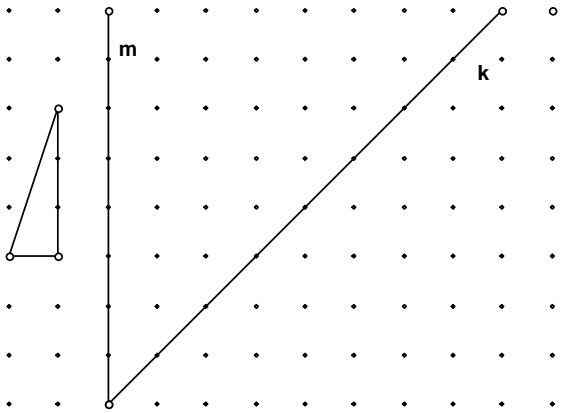

Show the position of the triangle if you reflect first in m and then in k:

This same thing can be done by a rotation. Estimate the rotation point and angle:

3.

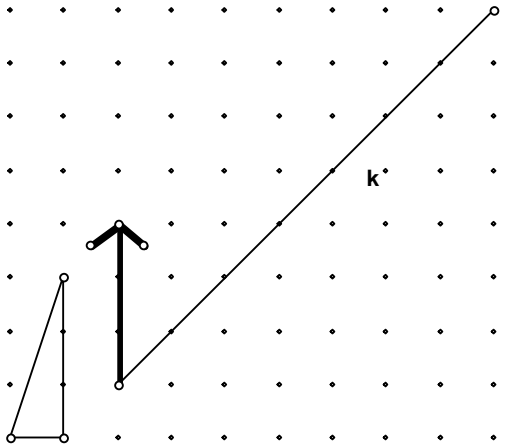

Show the result of first translating along the vector, and then reflecting in the line k:

4.

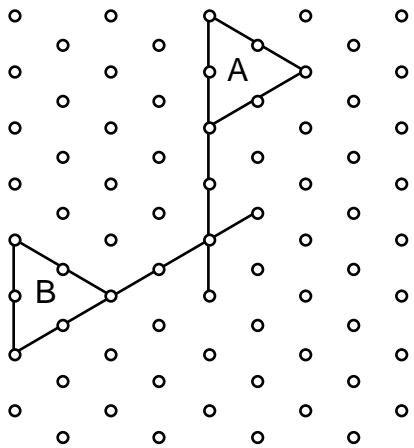

Completely describe the rigid motion (reflection, rotation or translation) that moves A to B:

Please note that P' is the image of the point P after the first transformation

5.a.

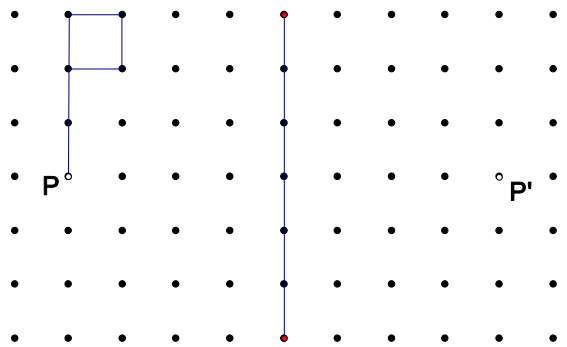

Show the final image of the flag after : first reflecting across the line, and then rotating 90° around point P'

5b.

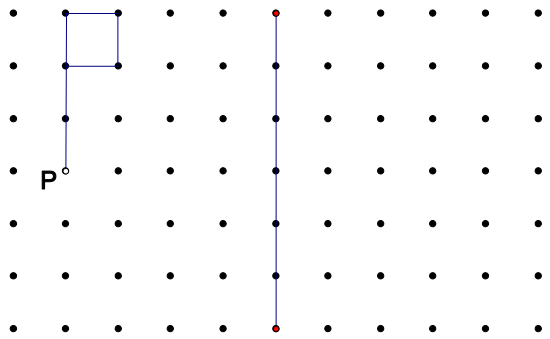

Show the final image of the flag after first rotating -90° about the point P, and then reflecting across the line

5c.

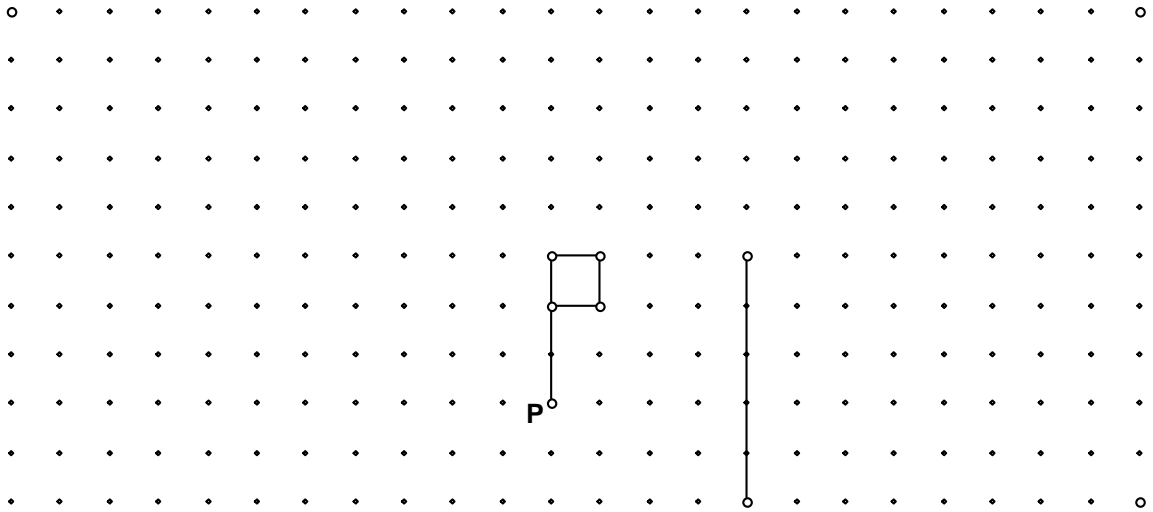

Show the final image of the flag after first reflecting across the line, and then rotating 90° around point P (not P').

6.

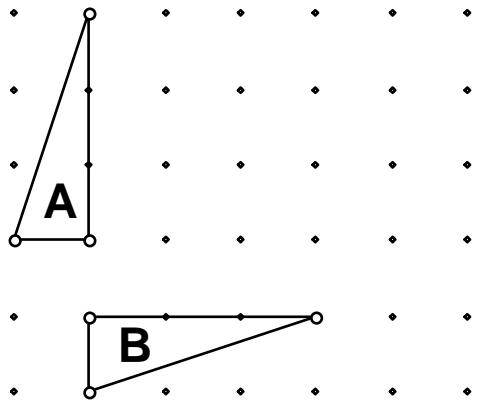

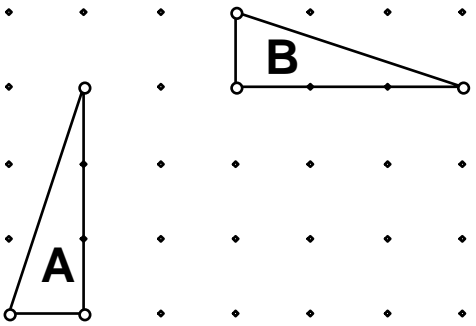

Describe with no more than 3 steps how to get from triangle A to triangle B:

7.

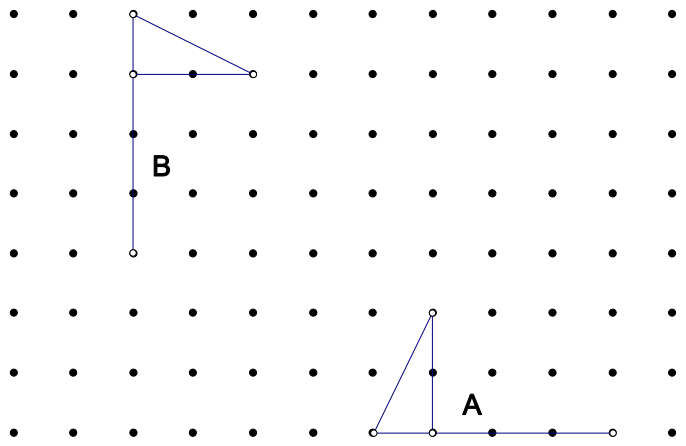

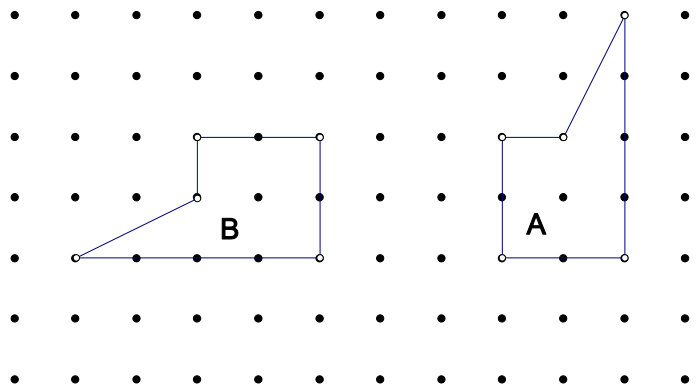

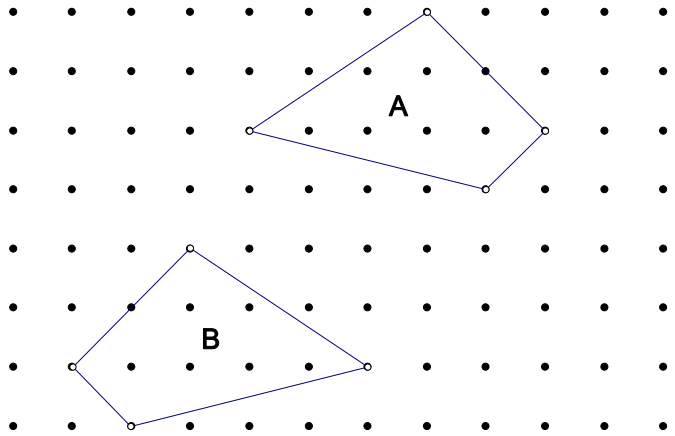

Describe with no more than 3 steps how to get from shape A to shape B in each problem: